STAAR®

State of Texas Assessments of Academic Readiness

GRADE 8

Social Studies

Administered May 2019

RELEASED

Copyright © 2019, Texas Education Agency. All rights reserved. Reproduction of all or portions of this work is prohibited without express written permission from the Texas Education Agency.

SOCIAL STUDIES

DIRECTIONS

Read each question carefully. Determine the best answer to the question from the four answer choices provided. Then fill in the answer on your answer document.

1

- In 1844, Samuel Morse and Alfred Vail sent the first telegraph message between Washington, D.C., and Baltimore, Maryland.
- In 1861, Western Union laid the first transcontinental telegraph line.
- In 1866, the first permanent telegraph cable was laid across the Atlantic Ocean.

What impact did this innovation have on daily life?

A It increased the regional differences among various groups of people across the country.

B It became a major method of long-distance communication for many years.

C It allowed people to sign legal documents from across the country.

D It was the government's only method to negotiate with foreign leaders.

2

British Colonial North America

Southern Colonies	New England Colonies
Warm, humid climate	Cold climate
Fertile soil	Rocky soil

The geographic factors in this table led primarily to the —

F founding of trade schools in some colonies

G development of different economies in the two regions

H establishment of import taxes in some colonies

J pattern of religious differences in the two regions

3 How did southern states respond to the ratification of the Fifteenth Amendment?

A By creating a segregated public education system

B By shutting down all remaining offices of Freedmen's Bureau

C By imposing requirements designed to deny African Americans the right to vote

D By forcing African Americans to work as tenant farmers and sharecroppers

---

4

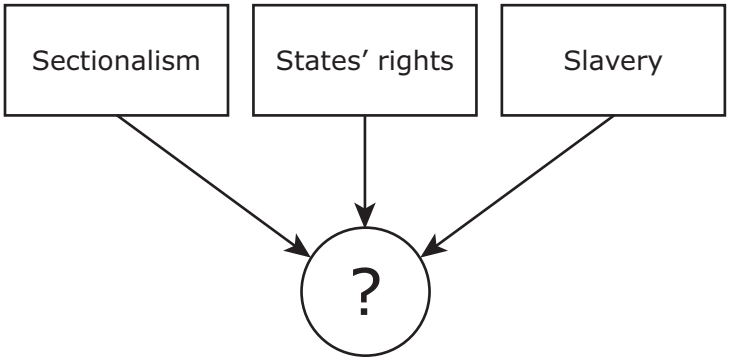

Which outcome best completes this diagram?

F American Revolution

G Popular Sovereignty

H Manifest Destiny

J Civil War

5

> With [Lucretia] Mott and three other women, Elizabeth [Cady Stanton] spearheaded the first women's rights convention in Seneca Falls in July 1848. At this gathering, she presented their Declaration of Rights and Sentiments, a document she composed. The Declaration and its 11 resolutions demanded social and political equality for all women, including its most controversial claim, the right to ____?____.
>
> —*Judith E. Harper, "Biography," from Resources for the Film* Not for Ourselves Alone, *PBS*

Which of the following best completes this excerpt?

A equal pay

B own property

C a public education

D vote

6 Which chart correctly identifies reasons for and against ratification of the proposed U.S. Constitution?

F Should the Proposed U.S. Constitution Be Ratified?

For	Against
The proposed document expands state authority.	The proposed document lacks a provision for a central bank.

G Should the Proposed U.S. Constitution Be Ratified?

For	Against
The proposed document prevents foreign entanglements.	The proposed document restricts the legislative branch.

H Should the Proposed U.S. Constitution Be Ratified?

For	Against
The proposed document increases the power of the national government.	The proposed document lacks a bill of rights.

J Should the Proposed U.S. Constitution Be Ratified?

For	Against
The proposed document expands the power of local governments.	The proposed document limits the authority of the executive branch.

7

Reasons for Seventeenth-Century
European Colonization of North America

1. To convert American Indians in the Southwest to Catholicism
2. To cultivate cash crops in the Chesapeake Bay area
3. To extract precious metals from mines in present-day Mexico
4. To profit from fur trading in the Great Lakes region

Which of these describes the primary reason for French colonization?

A 1

B 2

C 3

D 4

8

> We can give employment to from 50 to 100 girls, at the usual wages paid in this place. Our custom is to pay to new hands one dollar per week, & board in the Weaving & Dressing Rooms, & one dollar & a half & board, in the Carding & Spinning Rooms, until they can tend the Machines without assistance. After that they are paid for all the work they can get off. . . .
>
> —*John Clark, July 27, 1847*

The economic growth demonstrated by this recruitment letter was primarily a result of —

F the passage of strict federal labor laws

G the abolition of the slave trade

H the expansion of the cottage industry system

J the new production methods of industrialization

9

> We whose names are underwritten . . . do by these presents solemnly and mutually in the presence of God, and one of another, covenant and combine ourselves together into a civil Body Politick, for our better Ordering and Preservation, and Furtherance of the Ends aforesaid: And by Virtue hereof do enact, constitute and frame, such just and equal Laws, Ordinances, Acts, Constitutions, and Officers, from time to time, as shall be thought most meet and convenient for the general Good of the Colony; unto which we promise all due Submission and Obedience.
>
> —*Mayflower Compact, 1620*

For what reason did a group of colonists agree to this compact?

A To declare independence from all European nations

B To form a social contract among themselves

C To demonstrate goodwill toward local American Indians

D To establish trade relations with other colonies

---

10 Which phrase best represents the U.S. principle of republicanism?

F The creation of a Congress to carry out the will of the people

G The establishment of courts to interpret laws and government actions

H The division of power between a federal government and state governments

J The power of a court to declare a law unconstitutional

11

> The great idea in Article V [of the Constitution] is that change requires two elements: . . . national agreement, as well as agreement in most of the states, that an urgent problem exists that cannot be remedied by the courts, legislatures or Congress.
>
> —*Mary Frances Berry,* The New York Times*, September 13, 1987*

This author is expressing her opinion about —

A recalling members of Congress

B impeaching the President

C disobeying the Supreme Court

D amending the Constitution

12

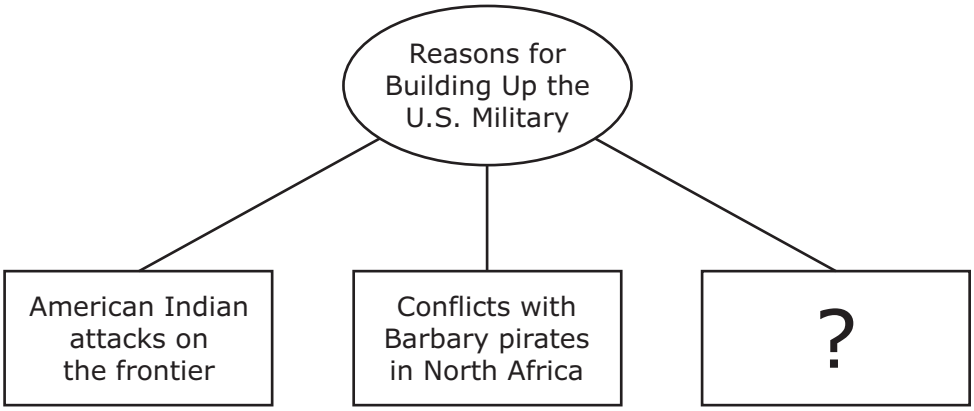

Which reason best completes the diagram?

F Requirements of an alliance with France

G Interest in conquering territories in South America

H British impressment of U.S. sailors

J Abolition of state militias

13

> That instrument [the Constitution] meant that its co-ordinate branches should be checks on each other. But the opinion which gives to the judges the right to decide what laws are constitutional, and what not, not only for themselves in their own sphere of action, but for the legislature & executive also in their spheres, would make the judiciary a despotic branch.
>
> *—Letter from Thomas Jefferson to Abigail Adams, September 11, 1804*

This excerpt supports the conclusion that Jefferson disagreed with —

A the congressional power of impeachment

B the presidential power to veto bills

C the states' power to amend the Constitution

D the Supreme Court's power of judicial review

14

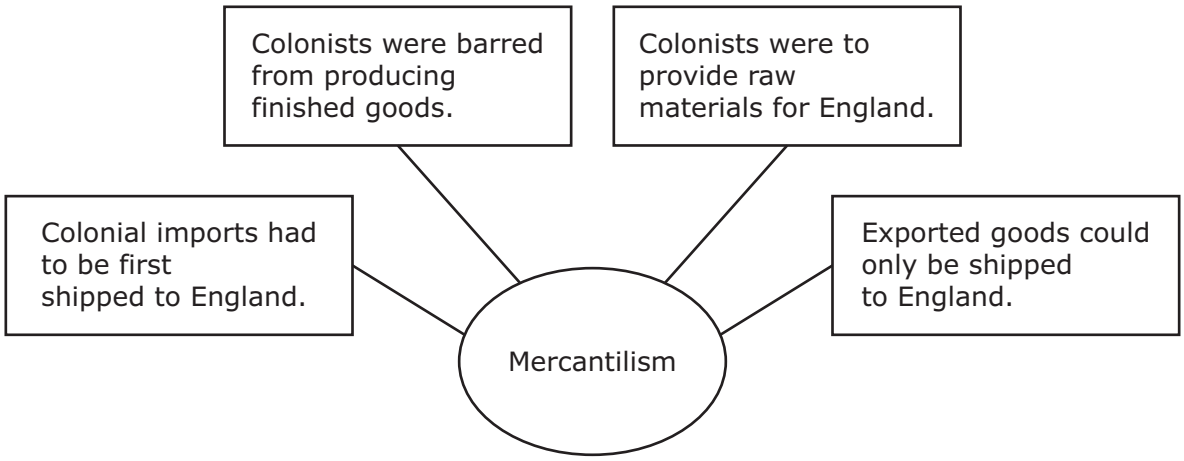

How did opposition to this system affect the economy of the early republic?

F The government prevented taxes on domestic goods.

G Cottage workers needed governmental assistance.

H Interstate trade taxes were forbidden.

J A free enterprise system was adopted.

15 Which action is one part of the official path to U.S. citizenship through the naturalization process?

A Attending college in the United States

B Being employed in the United States

C Passing a U.S. civics exam

D Working for the U.S. government

16

> Are you willing to . . . elect to all offices of Honor, Profit, or Trust, none but native born citizens of America, of this country to the exclusion of all foreigners . . . ?
>
> —*Examiner's questions for admittance to the Know-Nothing Party, 1854*

Which inference about the Know-Nothing Party is supported by the excerpt above?

F Its members blamed Irish immigrants for taking away jobs.

G The party encouraged western migration of settlers.

H Its members opposed enforcement of the Fugitive Slave Act in the Northeast.

J The party was in favor of universal suffrage.

17

Transformation of "The Star-Spangled Banner"

Francis Scott Key wrote a poem titled "The Defence of Fort McHenry" during the War of 1812.	→	The poem was combined with music and became a popular song known as "The Star-Spangled Banner."	→	"The Star-Spangled Banner" was adopted as the national anthem of the United States in 1931.

What is one reason this song has endured for so many years?

A The song was inspired by religious revivals.

B The song celebrates a patriotic act from the past.

C The song is about protecting the rights of people.

D The song was a theme for civil rights activism.

18

> As towns are established . . . along the rivers Savannah and Alatamaha, they will make such a barrier as will render the southern frontier of the British Colonies on the Continent of America, safe from Indian and other enemies.
>
> *—General James Oglethorpe, 1733*

Which human geographic factor most likely prompted this observation?

F The number of Quakers living in British colonies

G The Caribbean slave trade with British colonies

H The number of religious sects in the British colonies

J The Spanish land claims close to the British colonies

19 How did the Supreme Court decision in *Worcester v. Georgia* affect American Indians?

A The ruling gave the state authority over relations with American Indians.

B The state ignored the ruling and distributed Cherokee lands to white settlers.

C More American Indian tribes decided to grant licenses to missionaries to live on tribal lands.

D Reservation policies were overturned and replaced with land grants to individuals.

20

> All men are created equal, says the great Declaration and now a great act attests this verity. Today we make the Declaration a reality. . . . The Declaration was only half established by Independence. The greatest duty remained behind. In assuring the equal rights of all we complete the work.
>
> —*Senator Charles Sumner, 1870*

What is the "great act" referred to by Senator Sumner in this excerpt?

F The Senate's readmission of the last Confederate state

G The addition of Hiram Rhodes Revels to the U.S. Senate

H The Senate's acquittal of President Andrew Johnson

J The election of the first woman to the U.S. Senate

21

> [The] ____?____ consisted of several kinds of activity, distinguished by locale and expression of religious commitment. In New England, the renewed interest in religion inspired a wave of social activism. In western New York, the spirit of revival encouraged the emergence of new denominations. In the Appalachian region of Kentucky and Tennessee, the revival strengthened the Methodists and the Baptists, and spawned a new form of religious expression—the camp meeting.
>
> —Outline of U.S. History, *Bureau of International Information Programs, U.S. Department of State, 2011*

Which term best completes this excerpt?

A Second Great Awakening

B temperance movement

C Era of Good Feelings

D abolitionist movement

---

22 Why did slavery become a widespread practice in the United States during the early nineteenth century?

F The system of indentured servitude was banned.

G The need for agricultural labor increased as a result of expanded cotton production.

H Improved transportation systems made it easier for workers to migrate.

J Advancements in technology led to the need for skilled workers.

23

> With malice toward none, with charity for all, with firmness in the right as God gives us to see the right, let us strive on to finish the work we are in, to bind up the nation's wounds, to care for him who shall have borne the battle and for his widow and his orphan, to do all which may achieve and cherish a just and lasting peace among ourselves and with all nations.
>
> *—President Abraham Lincoln, second inaugural address, March 4, 1865*

Which leadership quality does President Lincoln best demonstrate in this address?

A Inspiration — He wants the Union to be a model of democracy for all nations.

B Compassion — He wants to help those who suffered during the Civil War.

C Persistence — He believes the Union must surrender in order to have peace.

D Confidence — He believes history would prove him correct to fight in the Civil War.

24

> *Resolved*, that the taxation of the people by themselves, or by persons chosen by themselves to represent them . . . is the only security against a burdensome taxation . . .
>
> *—Virginia Stamp Act Resolutions, May 30, 1765*

Which statement best explains why this resolution was adopted?

F Colonists were upset by the punishment imposed after the Boston Tea Party.

G Colonists created this in order to address the causes of the Boston Massacre.

H Colonists were opposed to colonial laws being created only by Parliament.

J Colonists wanted to expand powers given to governors appointed by King George III.

25 According to the Northwest Ordinance, which condition did a U.S. territory have to meet in order to apply for statehood?

A Have a population of sixty thousand free settlers

B Hold a vote on whether to become a free or slave territory

C Establish one public school per district

D Have a territorial governor appointed by the president

26

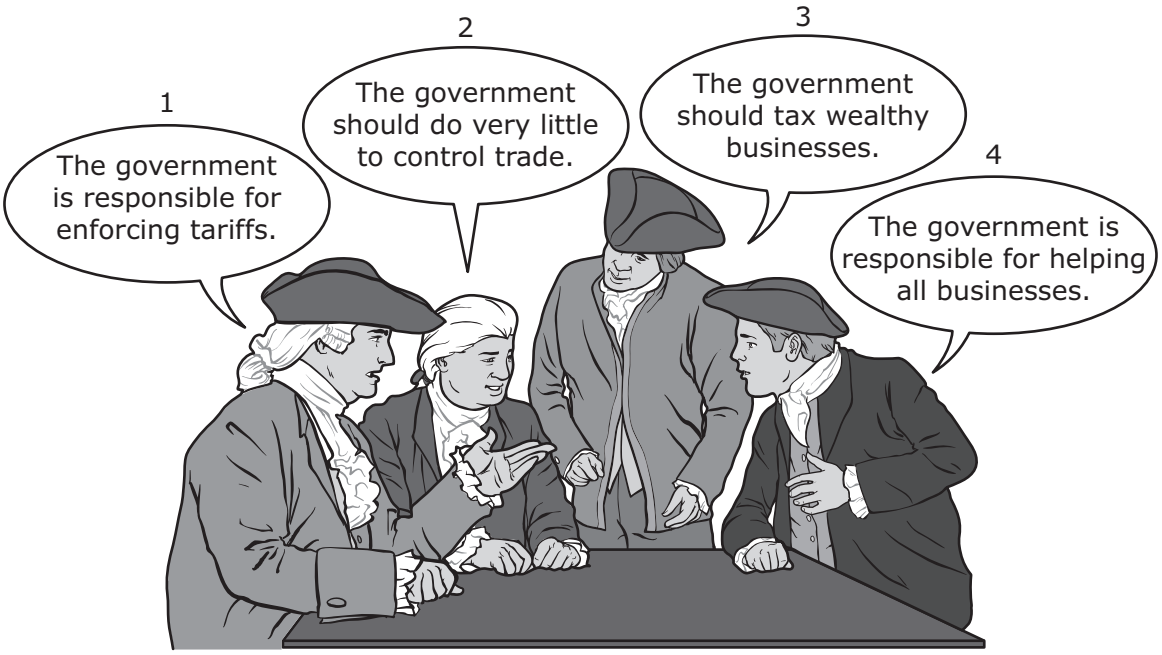

Which person is most likely a supporter of free enterprise?

F 1

G 2

H 3

J 4

27 Which factor contributed to the founding of new religious groups in the United States?

A Freedoms listed in the Bill of Rights

B Expansion of individual voting rights

C Growth of abolitionist movements

D Beliefs expressed by Transcendentalists

---

28 Which constitutional issue led to the Nullification Crisis of 1832?

F Do courts have the power to rule on the constitutionality of state laws?

G Does the president have the authority to use the military to enforce the law?

H Does the federal government have the authority to enact laws regarding slavery?

J Do states have the power to declare a federal law unconstitutional?

29

- Brook Farm community members practiced plain living according to transcendentalist philosophy.
- The Amana Colonies established a network of villages with an agricultural base.
- Shakers practiced communal living, pacifism, and gender equality.

The communities in this list were established in America during the eighteenth and nineteenth centuries. What did they have in common?

A They were dedicated to improving working conditions in factories.

B They served as refuges for escaped slaves.

C They attempted to expand suffrage.

D They were devoted to creating ideal societies.

30 Which grievance from the Declaration of Independence is addressed by the Sixth Amendment to the U.S. Constitution?

F "He has dissolved Representative Houses repeatedly."

G "For depriving us in many cases, of the benefits of Trial by Jury . . ."

H "He has obstructed the . . . Laws for establishing Judiciary powers."

J "For Quartering large bodies of armed troops among us . . ."

---

31 What reason did President James K. Polk give when he asked Congress to declare war against Mexico?

A To stop Mexican attacks against U.S. territory

B To prevent human rights abuses in Mexico

C To preserve religious freedom within Texas

D To ensure slavery would continue in Texas

32

> The American continents, by the free and independent condition which they have assumed and maintain, are henceforth not to be considered as subjects for future colonization by any European Power.
>
> —*President James Monroe, message to Congress, 1823*

What was the main reason President Monroe made this statement?

F To strengthen political alliances with European allies

G To address European competition for natural resources

H To increase U.S. military readiness for European expansionism

J To prevent European intervention in countries near the United States

---

33

1	2
• Continental Army • English Army	• George Washington • Paul Revere
3	**4**
• Virginia Plan • New Jersey Plan	• Thomas Jefferson • Alexander Hamilton

Which pair contributed to the development of political parties in the United States?

A 1

B 2

C 3

D 4

34

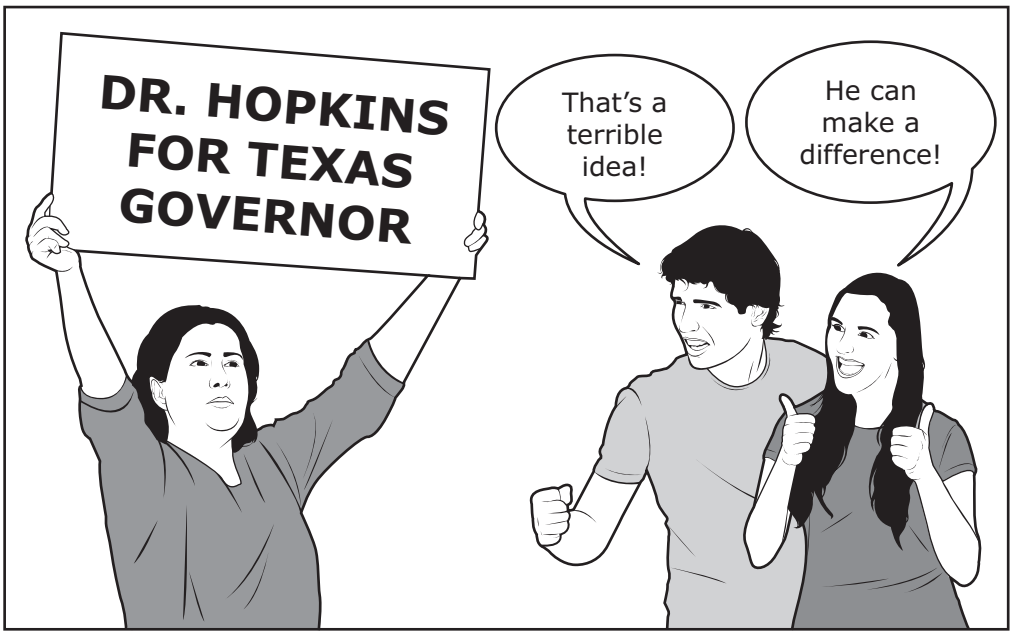

Why is this type of interaction important in U.S. society?

F Free speech allows people to help create a better government.

G Due process laws are guaranteed by the Fifth Amendment.

H Individual protections are guaranteed by the Fourteenth Amendment.

J Freedom of the press helps the government respond to public opinion.

---

35 Which event occurred as a result of General Cornwallis's surrender at the Battle of Yorktown?

A France recognized American independence and declared war against Great Britain.

B The Second Continental Congress agreed to the Articles of Confederation.

C Great Britain and the United States signed the Treaty of Paris.

D The Second Continental Congress sent the Olive Branch Petition to King George III.

36 Which box lists three factors that contributed most to the rapid industrialization and urbanization of the United States?

F

- Fertile soil
- Mild climate
- Unskilled labor

G

- Investment capital
- New means of transport
- Large labor force

H

- Telegraph
- Nativism
- Cotton gin

J

- Protective tariffs
- Abundant land
- Slavery

---

37 In the 1630s, Thomas Hooker and Roger Williams disagreed with the religious leaders of Massachusetts. These disagreements were resolved when Hooker and Williams —

A left Massachusetts and established new colonies

B founded new political parties in the Massachusetts Bay area

C petitioned Parliament to revise the Massachusetts Bay charter

D left Massachusetts and explored the Mississippi Valley

38 What was one result of the election of Andrew Jackson in 1828?

F Renewal of the charter of the Bank of the United States

G Elimination of the spoils system

H Ratification of the Fifteenth Amendment

J Increased levels of voter participation

---

39 What was one effect of the Fugitive Slave Act of 1850?

A The Republican Party lost influence in the federal legislature.

B The Missouri Compromise was deemed unconstitutional by federal courts.

C Tensions among the populations of northern and southern states increased.

D Immigrants were forced to relocate from eastern cities to western territories.

40

California Census Data

Year	Population
1850	92,597
1860	379,994

Source: U.S. Census Bureau

Which factor contributed most to the population change shown in this table?

F Completion of the Erie Canal

G Discovery of gold at Sutter's Mill

H Completion of the Transcontinental Railroad

J Relocation of American Indians to reservations

41 How were former Confederate leaders treated under the Radical Reconstruction plan?

A They were denied citizenship because it was believed they had started the war.

B They were required to enlist in the U.S. Army for two years.

C They were denied the ability to obtain political positions.

D They were allowed to obtain federal loans to help restore the cotton industry.

42

Regional Impacts of the Embargo of 1807

New England	The West	The South
?	Wheat and corn prices dropped as supplies flooded the domestic market.	Planters suffered financial losses because surplus tobacco and cotton could not be exported.

Which sentence best completes this table?

F Prices for manufactured goods decreased.

G Factories closed as workers returned to farms.

H A decline in foreign trade damaged the commercial shipping industry.

J Fishing revenues decreased as a result of reduced demand.

43

- Responsibility: Second President of the United States
- Courage: Defending Redcoats at the Boston Massacre Trial
- Perseverance: Negotiating the Treaty of Paris

This list refers to the contributions of which Founding Father?

A John Adams

B Benjamin Franklin

C James Madison

D John Jay

44

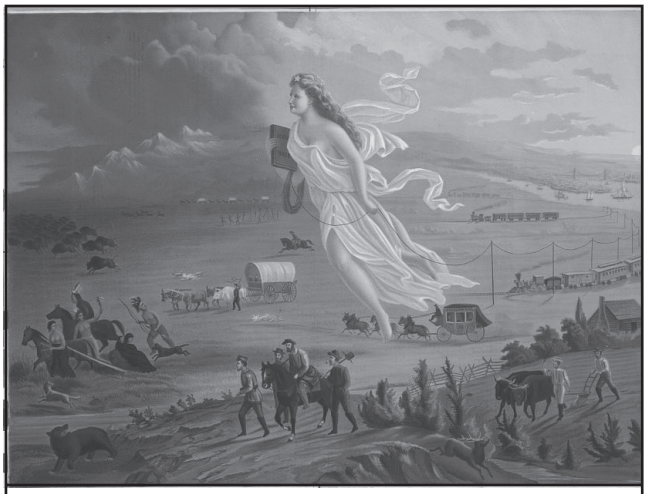

American Progress

Source: Library of Congress,
Prints and Photographs Division

Where would a history student most likely find this image?

F In a biography of early Spanish explorers

G In a museum exhibit about the Civil War

H In an academic presentation about Manifest Destiny

J In a textbook about European immigration

BE SURE YOU HAVE RECORDED ALL OF YOUR ANSWERS ON THE ANSWER DOCUMENT.

STOP

STAAR
GRADE 8
Social Studies
May 2019